Prénom : _____ Date : _____

La soustraction

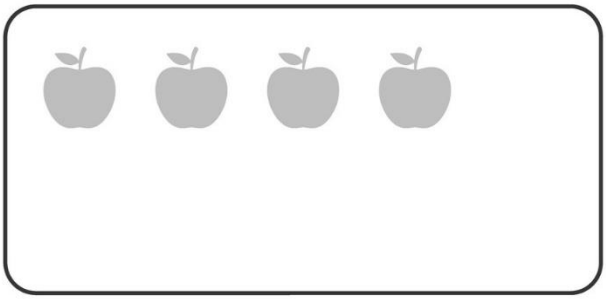

4 - 4 = __

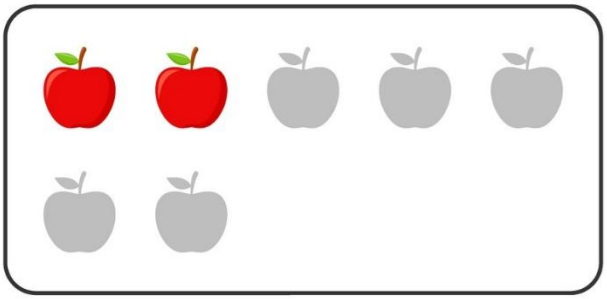

7 - 5 = __

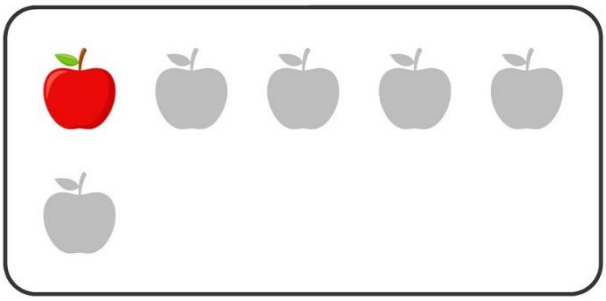

6 - 5 = __

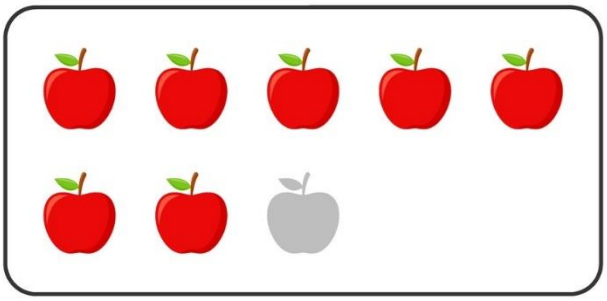

8 - 1 = __