MATHS

- ✓ *Identifier les chiffres jusqu'à 10.*
- ✓ *Dénombrer des quantités jusqu'à 10.*

Prénom : ……

Lundi	Mardi	Mercredi	Jeudi	Vendredi

Numération

1 Ecris dans la case combien il y a d'animaux dans chaque ligne.

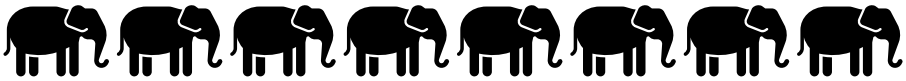

8

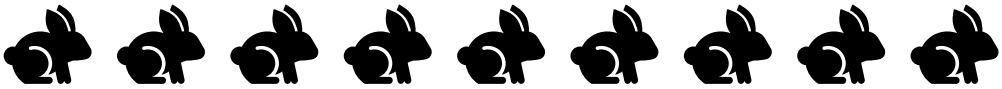

9

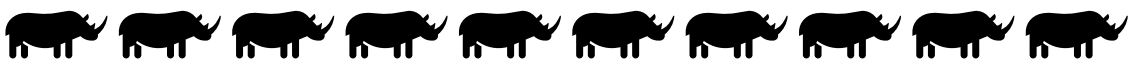

10

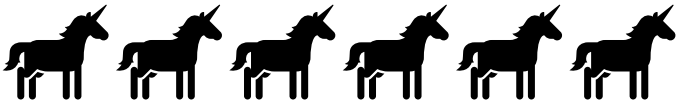

6

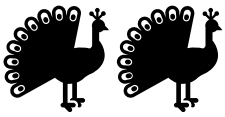

2

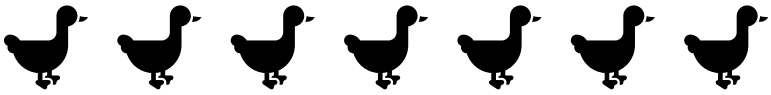

7

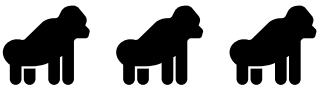

3

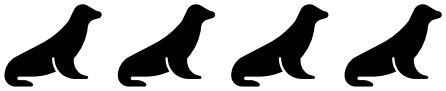

4

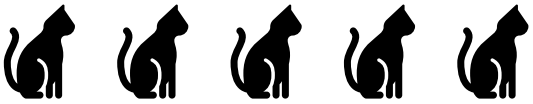

5

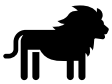

1

MAÎTRE LUCAS

2 Ecris le nombre de points dessinés.

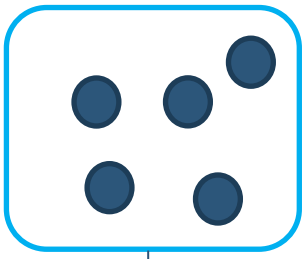

5

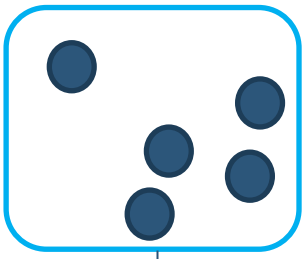

5

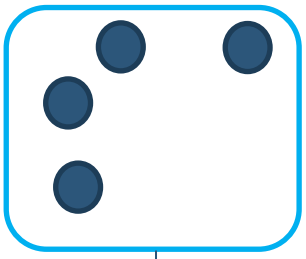

4

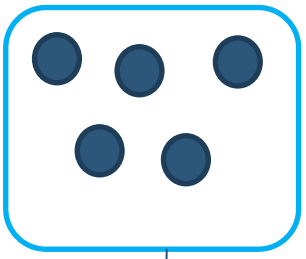

5

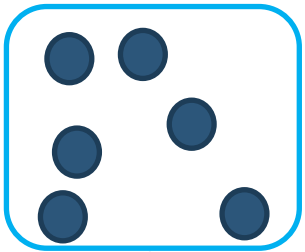

6

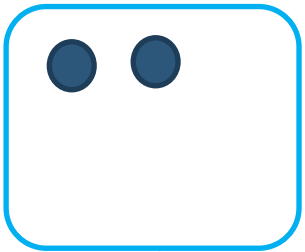

2

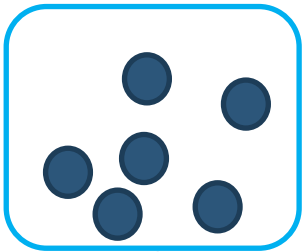

6

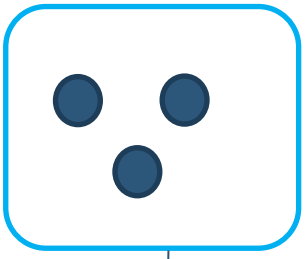

3

3 Dessine le nombre de points indiqués.

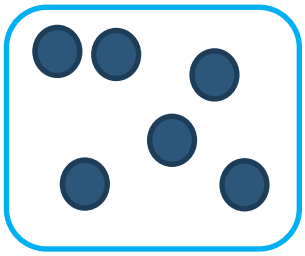

6

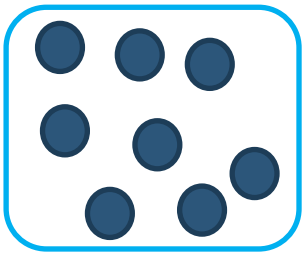

8

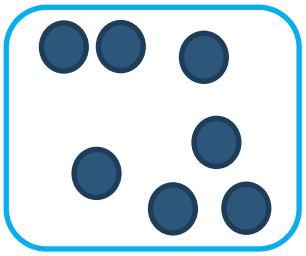

7

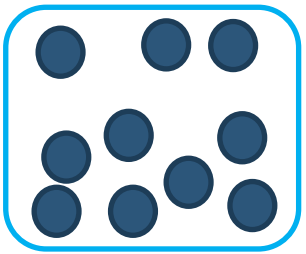

10

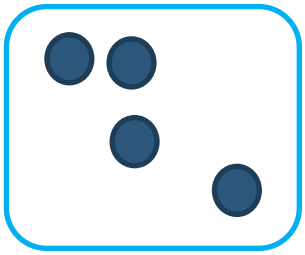

4

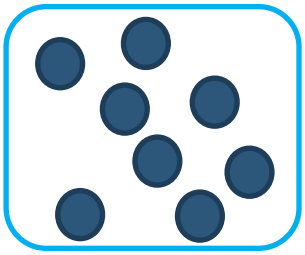

8

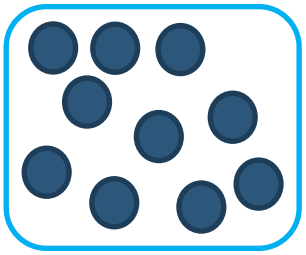

10

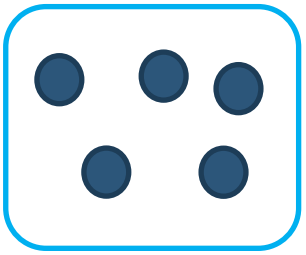

5

4 Ecris les nombres manquants.

1	2	3	4	5	6	7	8	9	10
1	2	3	4	5	6	7	8	9	10

5 Relie.

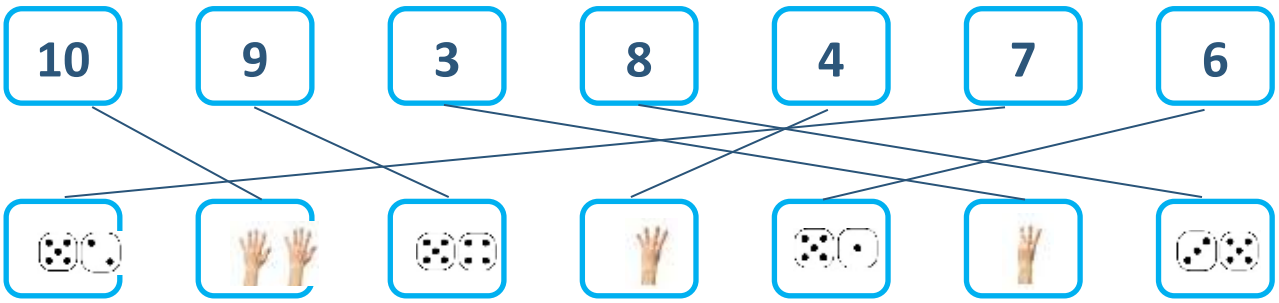

6 Trouve les nombres avant et après.

6	7	8
5	6	7
3	4	5
1	2	3

0	1	2
8	9	10
7	8	9
5	6	7

0	2	3
7	8	9
8	9	10
7	8	9

7 Entoure le nombre le plus grand.

8 9	7 9	9 3
4 5	4 5	8 7
7 2	0 2	6 8

8 Combien d'éléphants ?

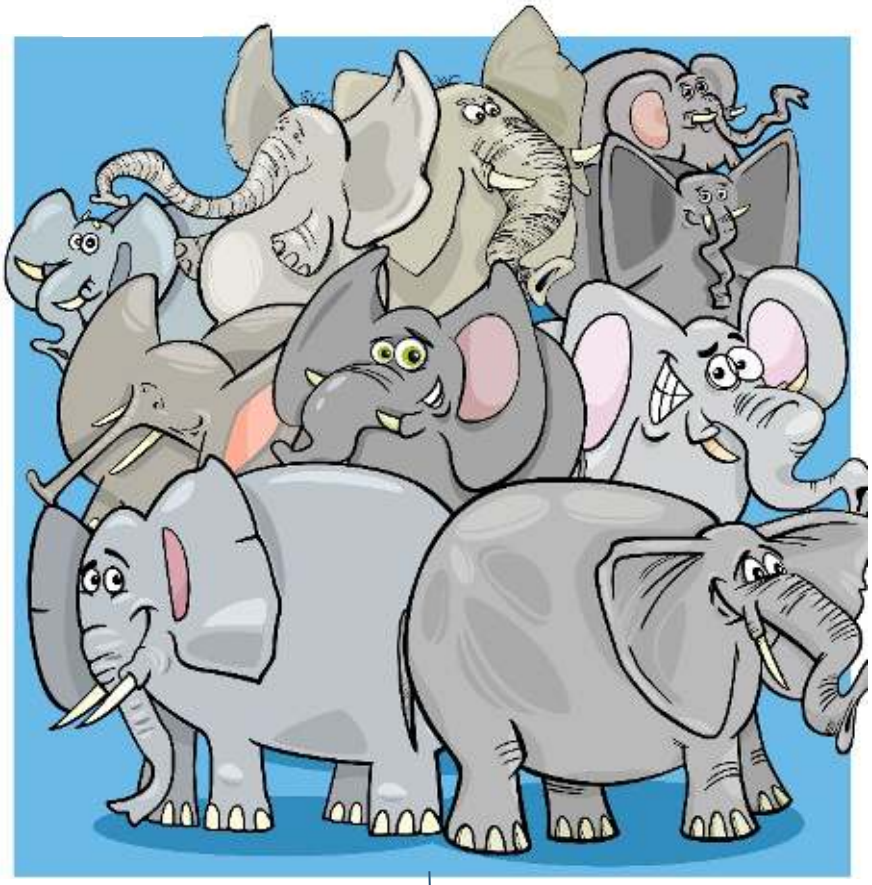

10

7 Combien de dinosaures ?

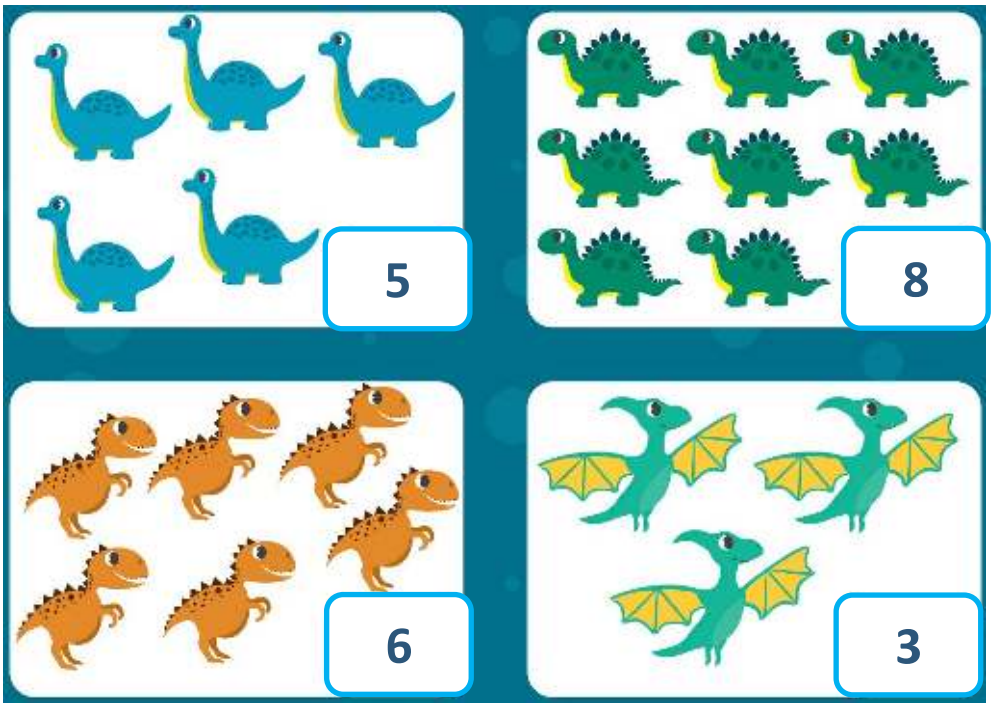

8 Combien d'insectes ?

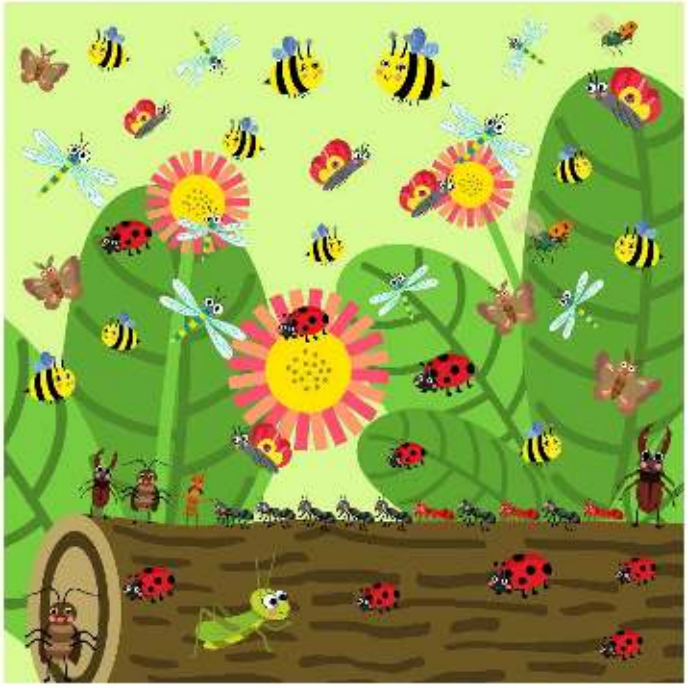

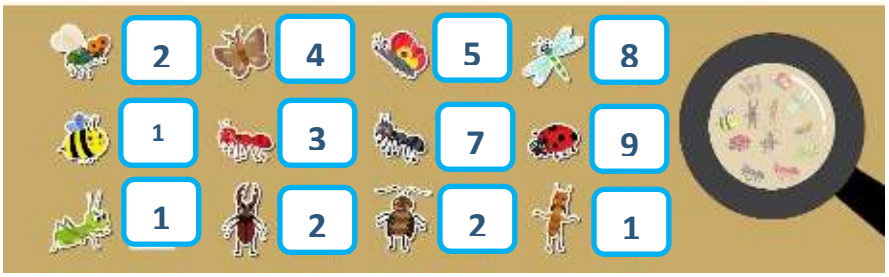